SAT MATH SECTION

Angles, Triangles, and Circles
(Practice Session)

PRACTICE PROBLEMS
25minutes !

Please take 25 minutes to solve this practice test before we correct it together.

25:00

SCULA

25minutes are finished!
Time for correction.

THANK YOU!

DO YOU HAVE ANY QUESTIONS?